NAME:_____

CLASS:_____

TEACHER:_____

CHALLENGE NUMBER: 19

ISOMETRIC sketching

GRADING					
PROJECTION	A	B	C	D	F
LINE QUALITY	A	B	C	D	F
ACCURACY	A	B	C	D	F
DIMENSIONING	A	B	C	D	F

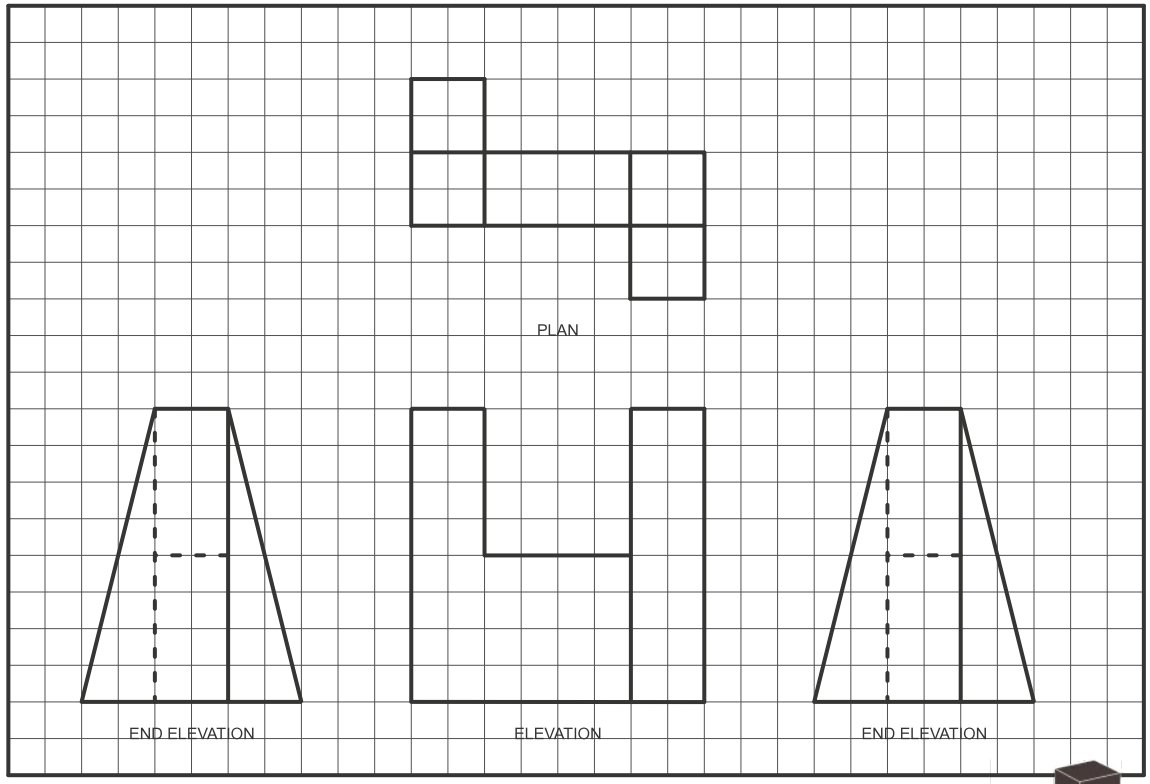

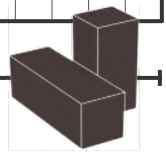

QUESTION:

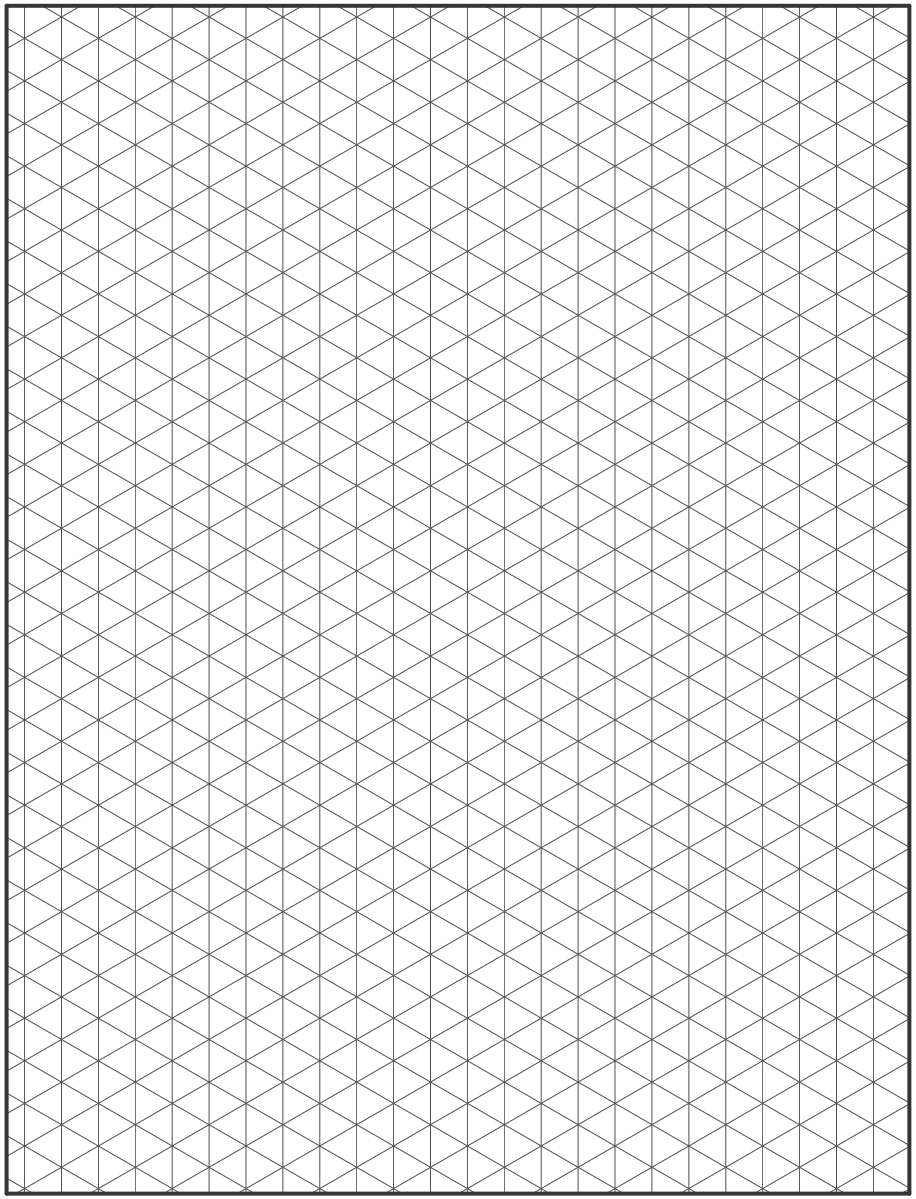

Describe the features of an ‘exploded isometric’. You may use sketches to support your answer.

_____

_____

_____

_____

_____

_____(3 MARKS)