NAME: _____

CLASS: _____

TEACHER: _____

CHALLENGE NUMBER: 10

ISOMETRIC sketching

GRADING					
PROJECTION	A	B	C	D	F
LINE QUALITY	A	B	C	D	F
ACCURACY	A	B	C	D	F
DIMENSIONING	A	B	C	D	F

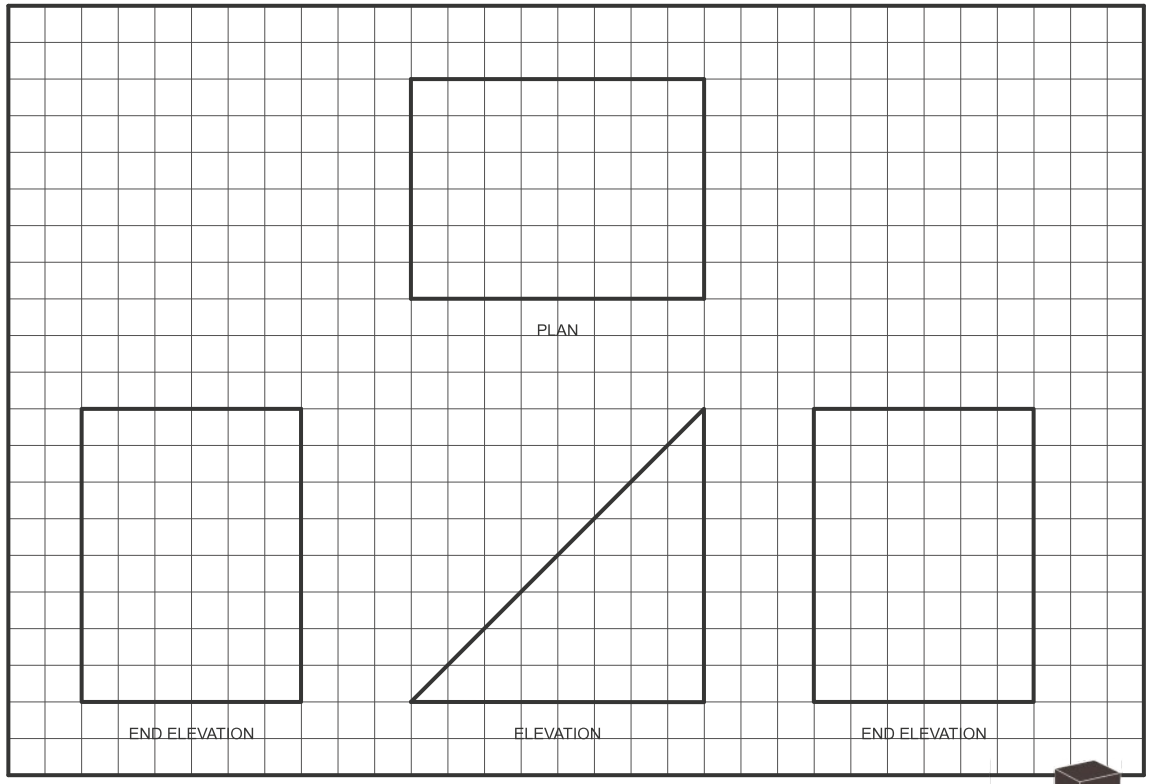

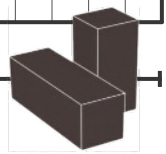

QUESTION:

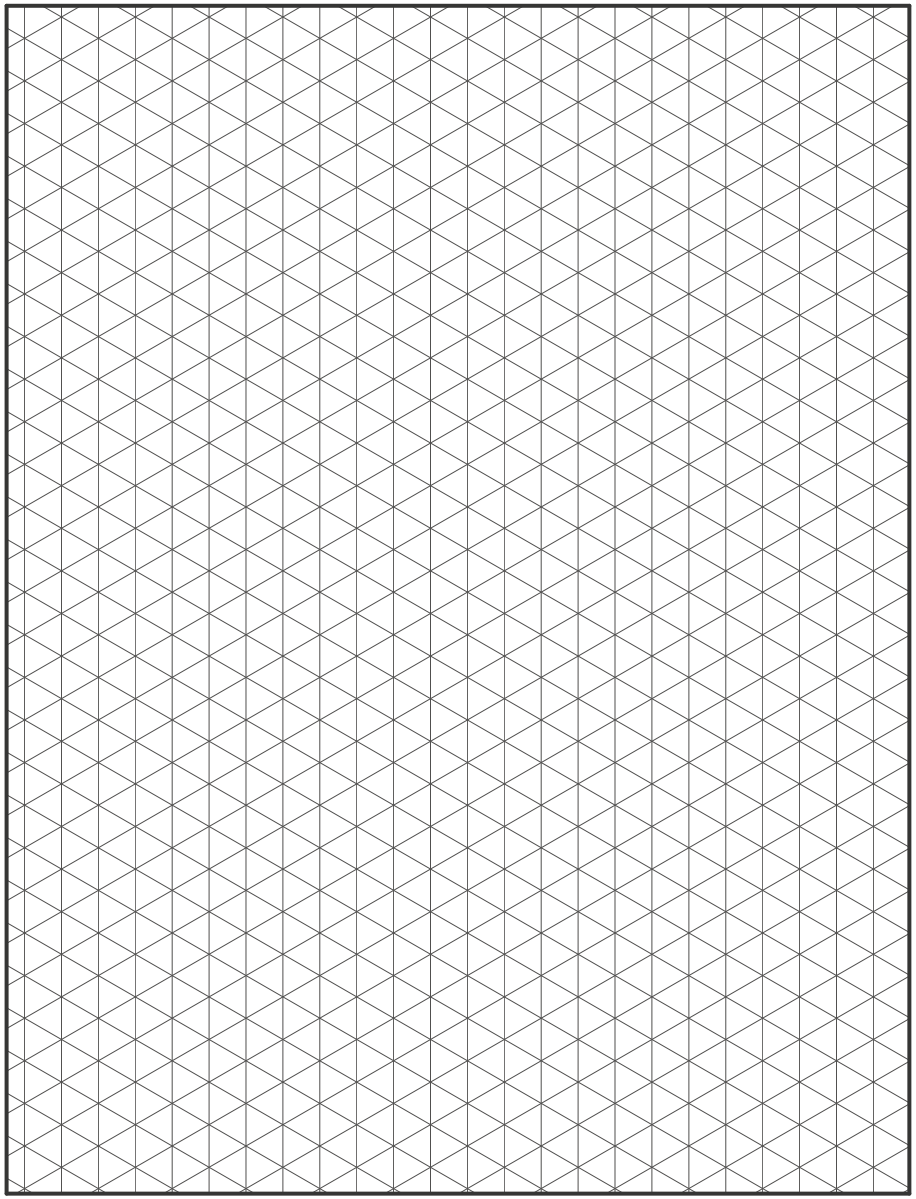

Technical and engineering graphics are often printed.

Describe two disadvantages to printing technical graphics.

_____

_____

_____

_____

_____ (2 MARKS)