DRAWING TITLE:	BASIC ORTHOGRAPHIC TASK 8
COURSE :	HIGHER GRAPHIC COMMUNICATION
PUPIL NAME :	
SCALE:	NTS
NOTES:	1. COMPLETE THE PLAN VIEW 2. CREATE A TWO-POINT PERSPECTIVE SKETCH OF THE BLOCK 3. MEASURE YOUR DRAWING AND CREATE A 3D CAD MODEL OF THE BLOCK

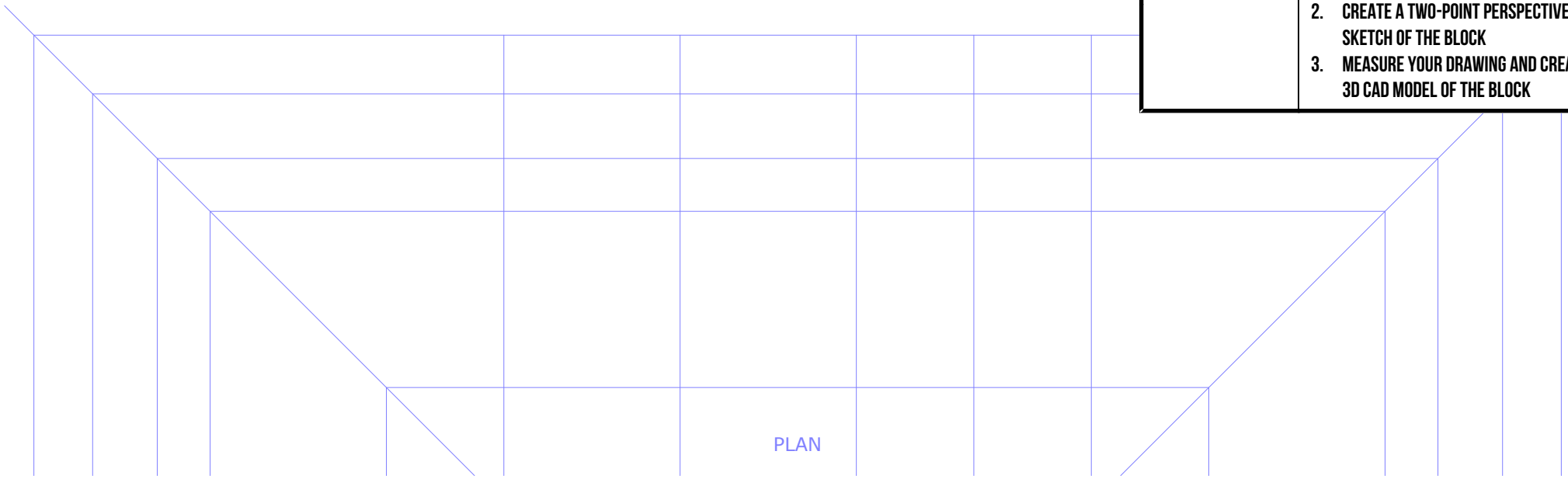

PLAN

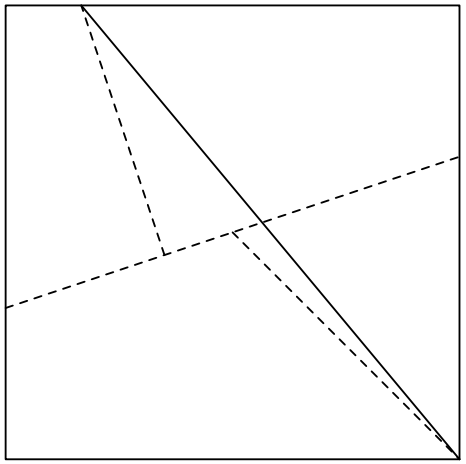

END ELEVATION

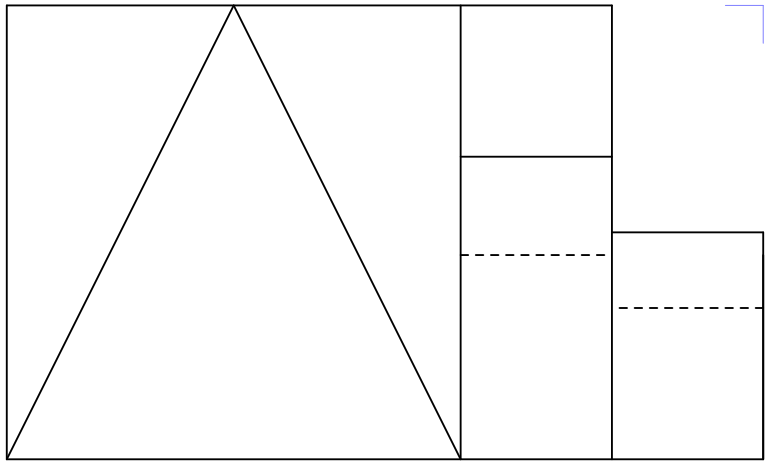

ELEVATION

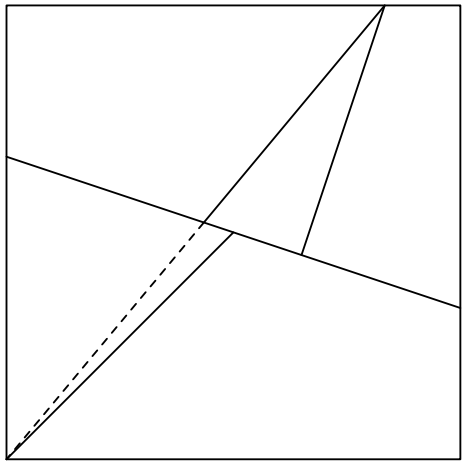

END ELEVATION