NAME:_____

CLASS:_____

TEACHER:_____

CHALLENGE NUMBER: 9

ISOMETRIC sketching

GRADING					
PROJECTION	A	B	C	D	F
LINE QUALITY	A	B	C	D	F
ACCURACY	A	B	C	D	F
DIMENSIONING	A	B	C	D	F

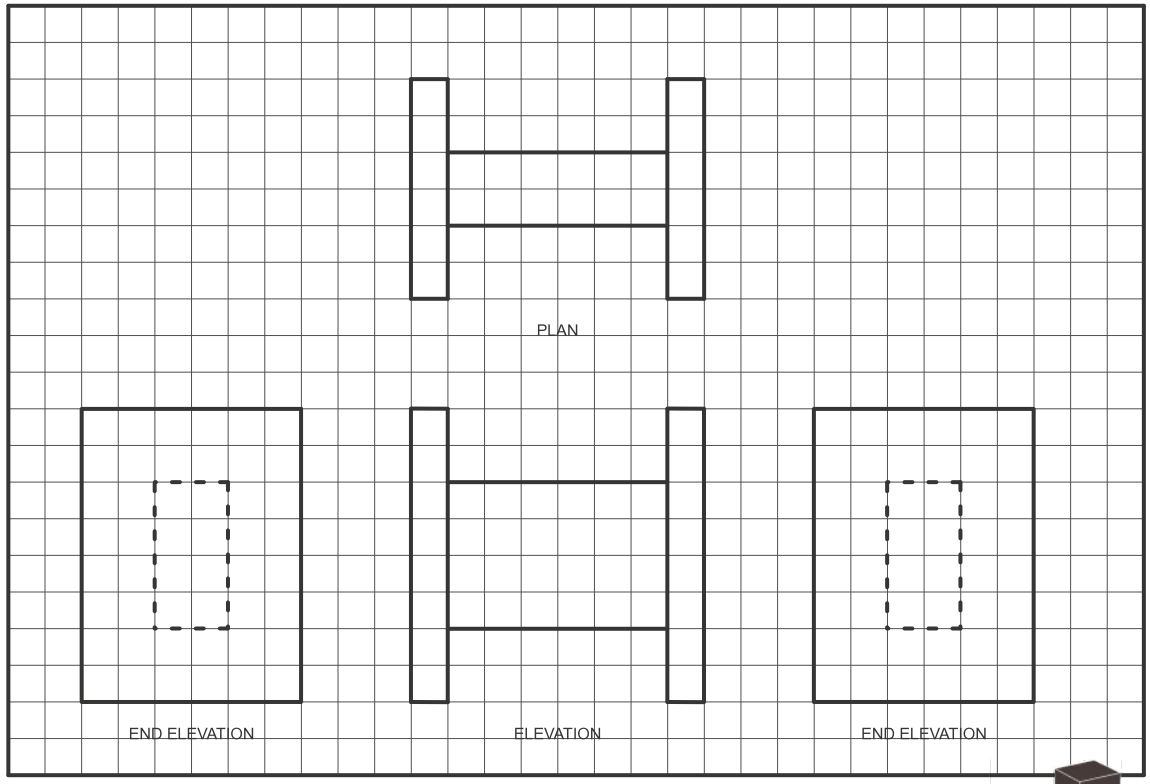

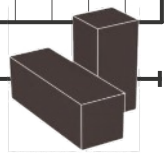

QUESTION:

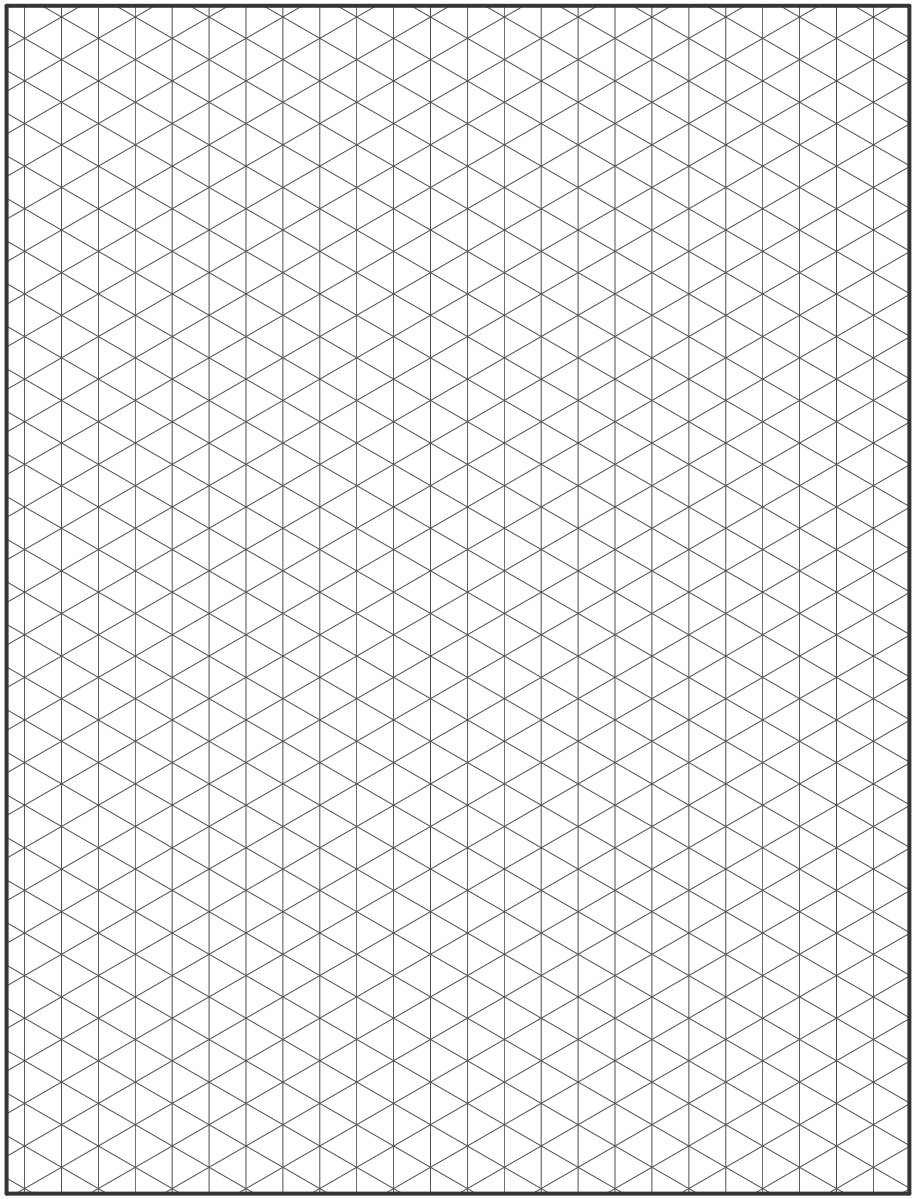

Technical drawings must follow '*BS8888*'.

Explain what '*BS8888*' is and why designers and engineers follow it.

_____

_____

_____

_____

_____(2 MARKS)